# Measurement

## Warm-Up

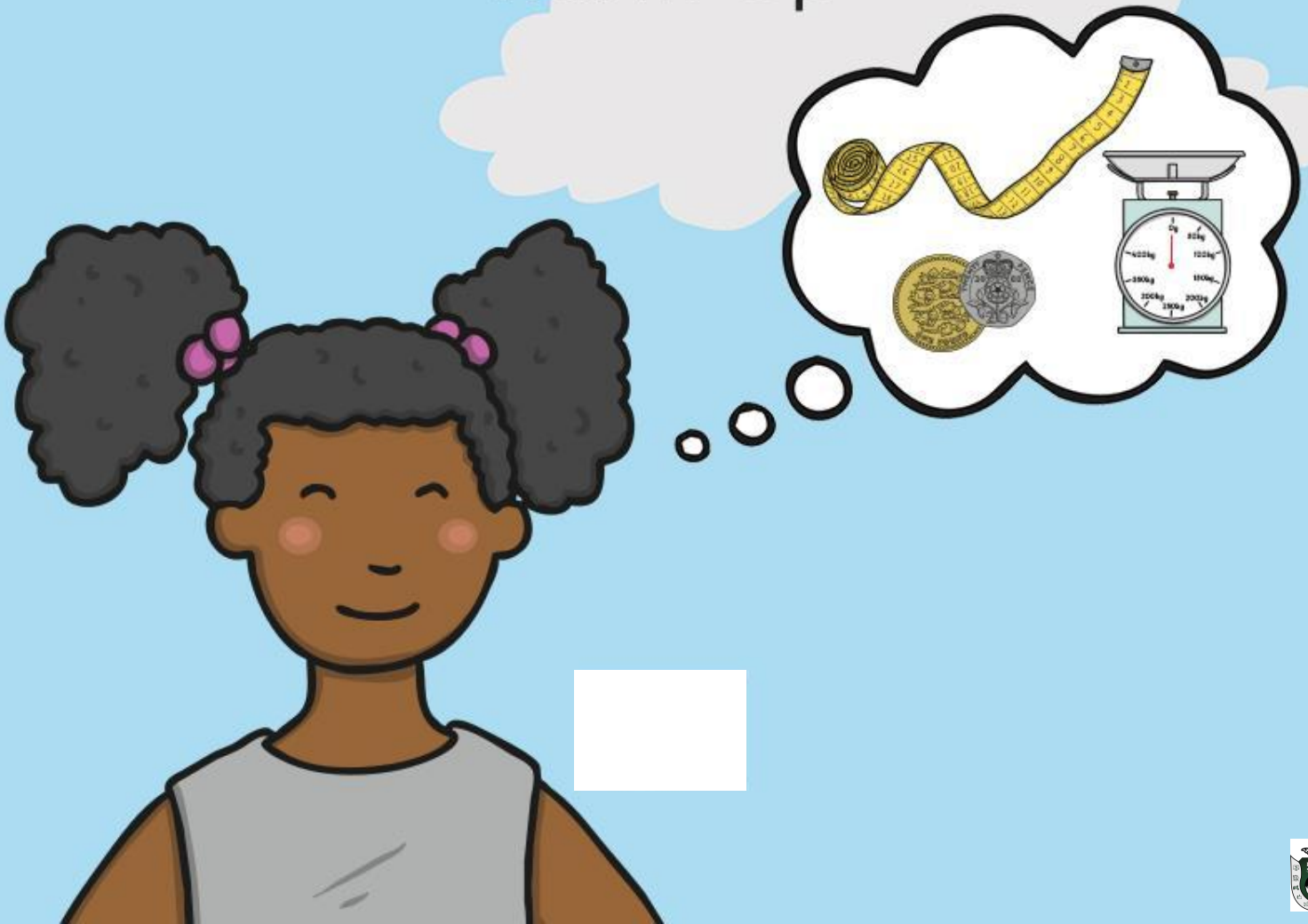

REGENT STUDIES
Focused education on life's walk!
www.regentstudies.com

# Which snake is longer?

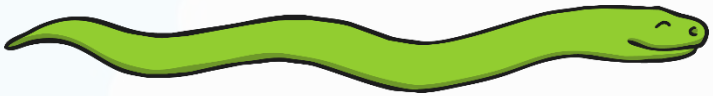

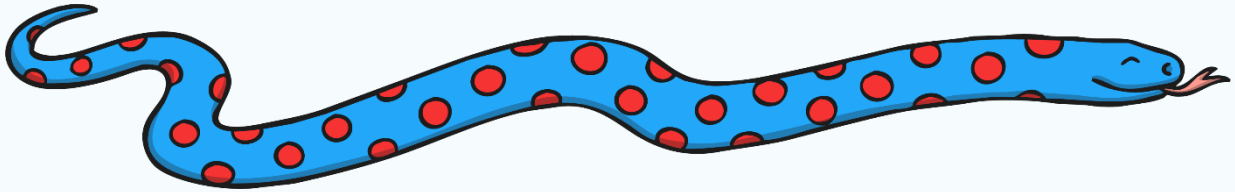

Show answer

REGENT STUDIES
Focused education on life's walk!
www.regentstudies.com

# Which snake is longer?

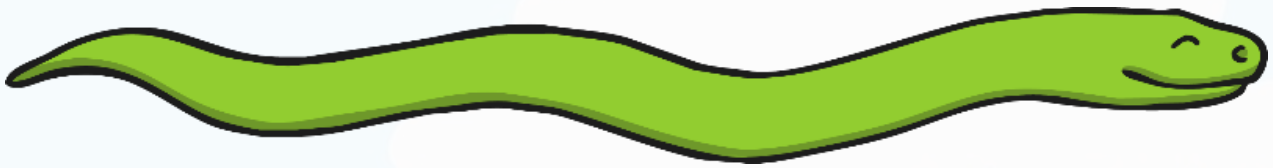

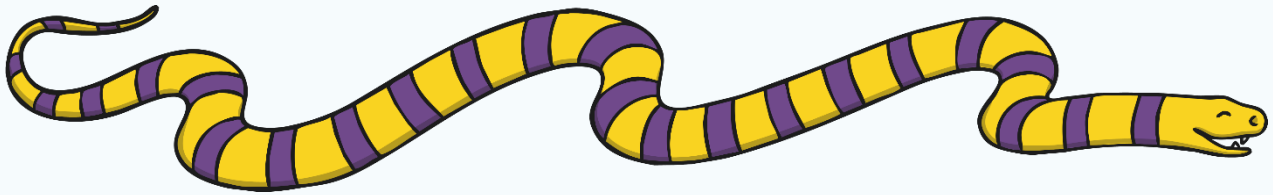

Show answer

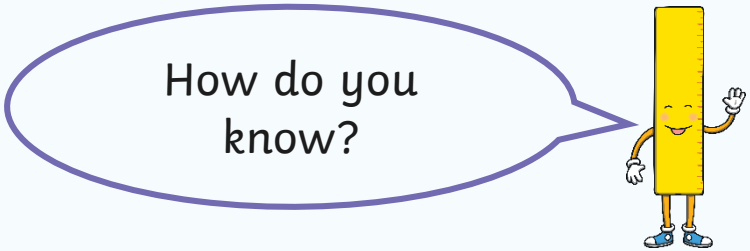


REGENT STUDIES
Focused education on life's walk!
www.regentstudies.com

# Which tree is shorter?

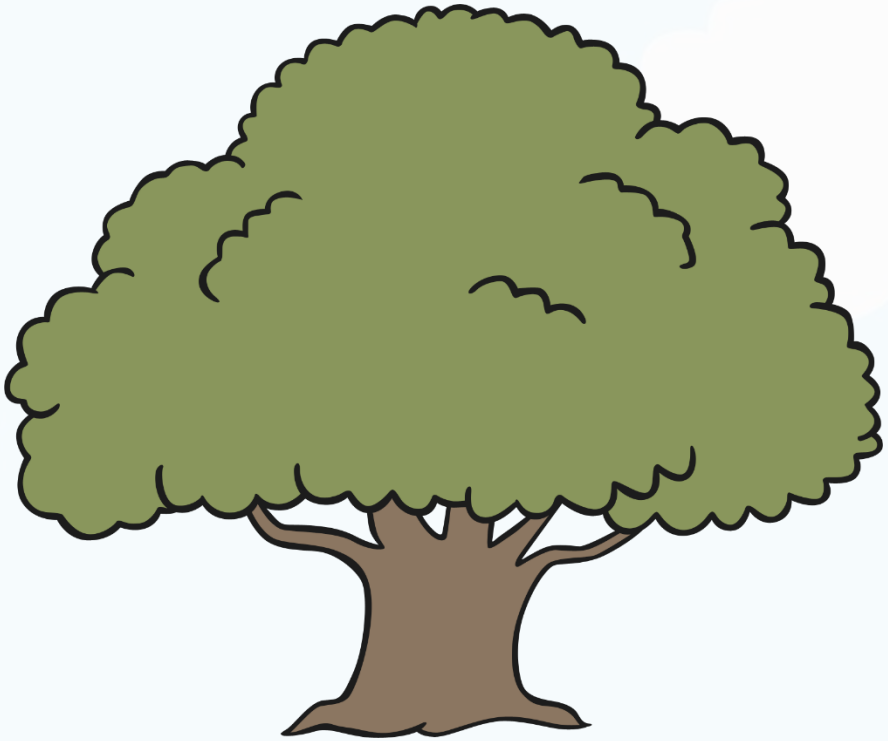

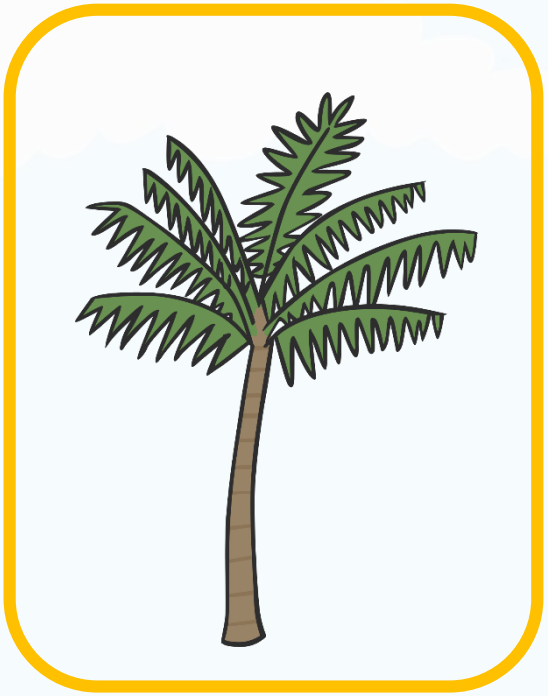

Show answer

REGENT STUDIES
Focused education on life's walk!
www.regentstudies.com

# Which pet is heavier?

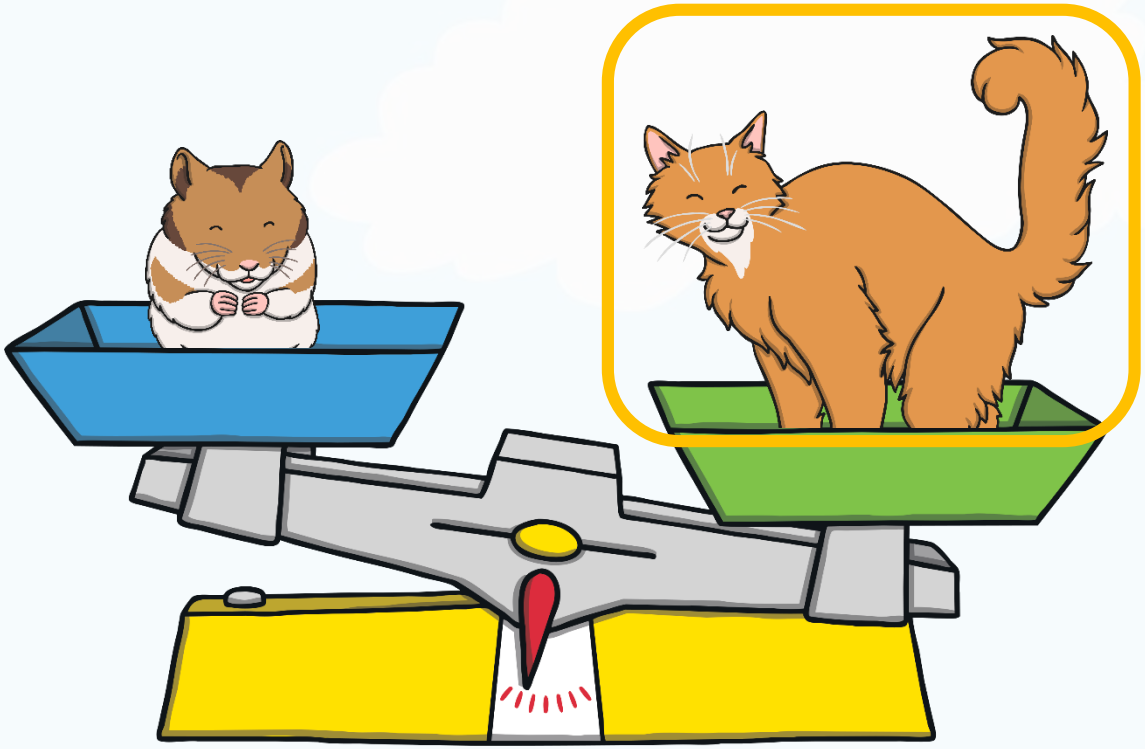

Show answer

REGENT STUDIES
Focused education on life's walk!
www.regentstudies.com

# What would happen?

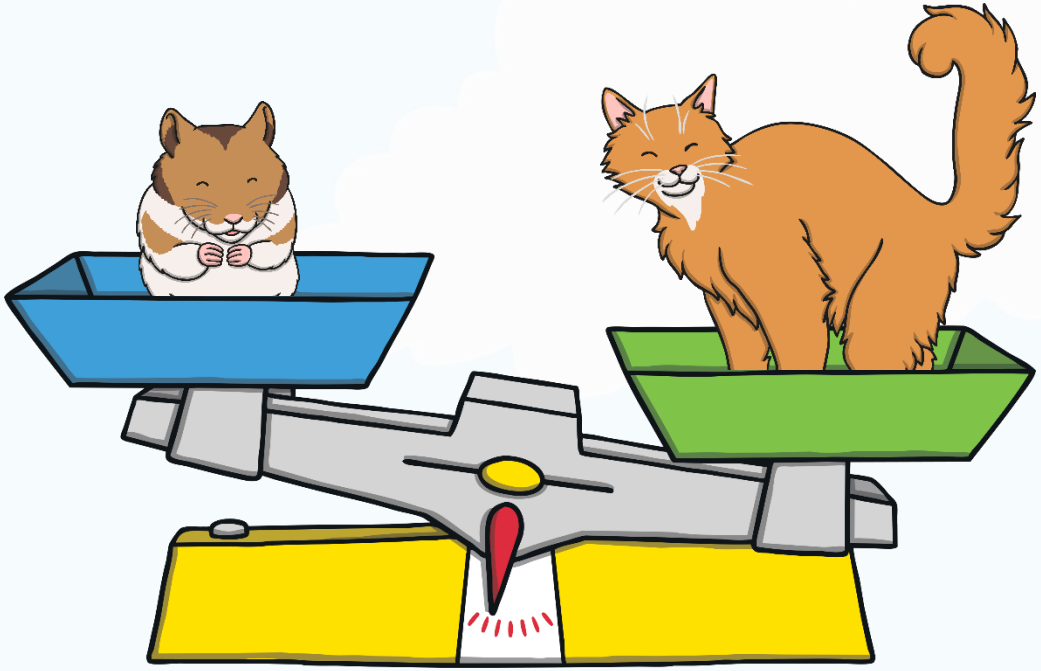

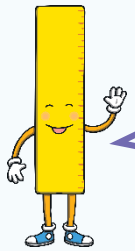

What would happen to the scales if you added another hamster?

REGENT STUDIES
Focused education on life's walk!
www.regentstudies.com

# Two of the bottles are more than half full. Which ones?

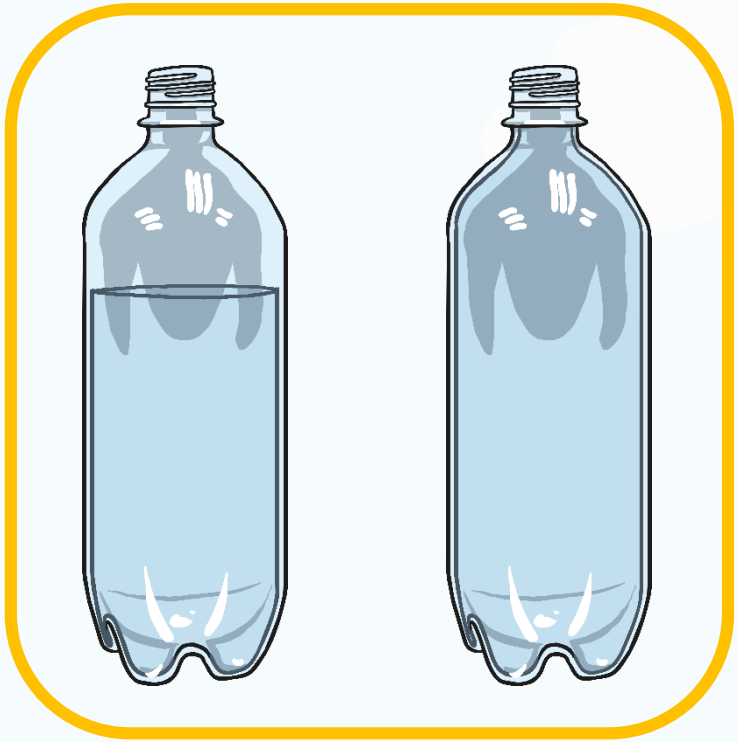

Show answer

REGENT STUDIES
Focused education on life's walk!
www.regentstudies.com

# A ruler is 30cm long. Can you find something that is shorter than a ruler?

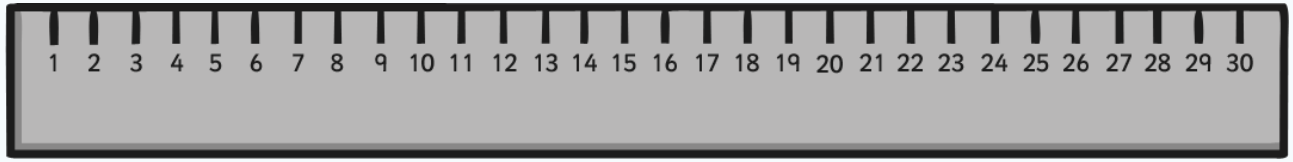


REGENT STUDIES
Focused education on life's walk!
www.regentstudies.com

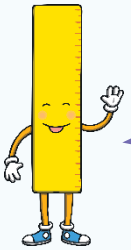

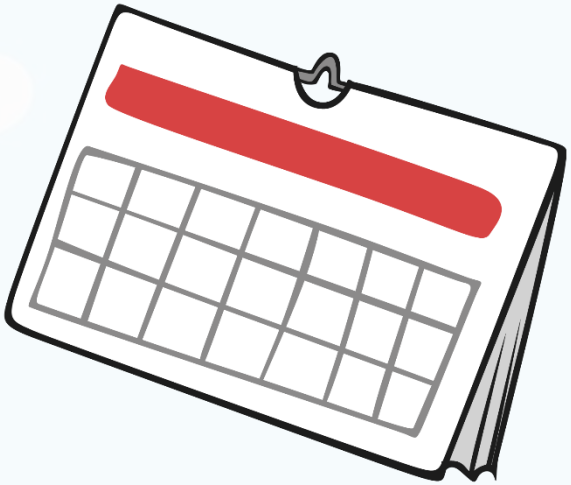

What day of the week is it today?

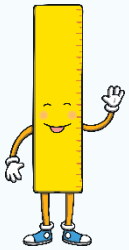

What day is it tomorrow?

REGENT STUDIES
Focused education on life's walk!
www.regentstudies.com

# What time does the clock show?

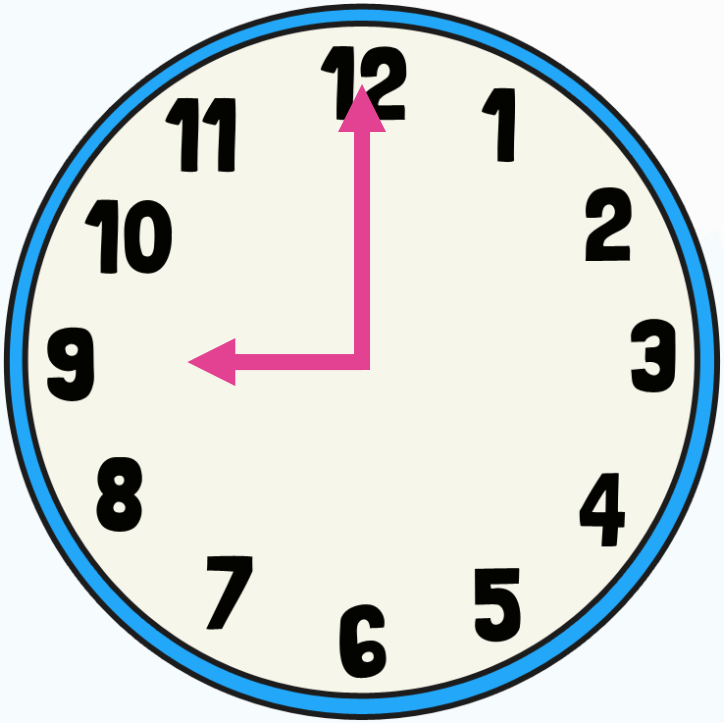


Show answer

9 o'clock

REGENT STUDIES
Focused education on life's walk!
www.regentstudies.com

# What time does the clock show?

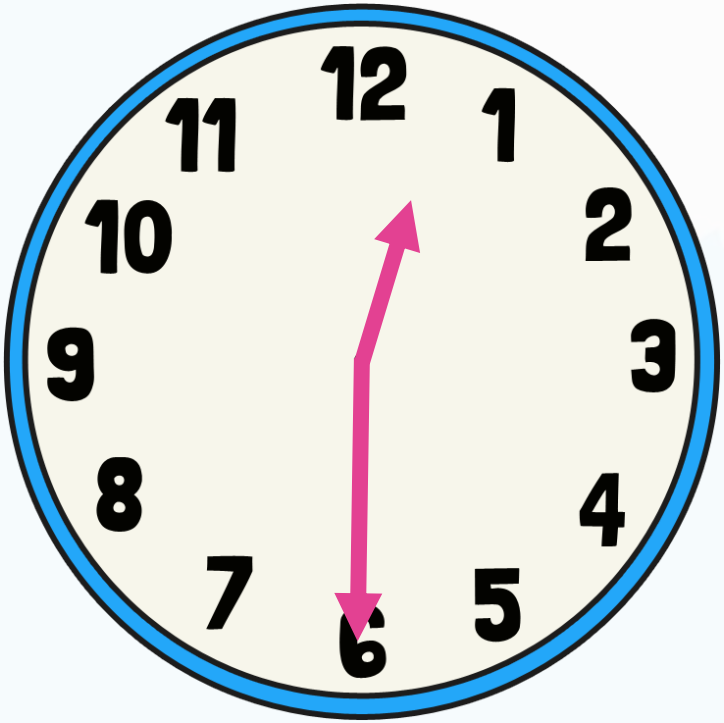


Show answer

half past 12

REGENT STUDIES
Focused education on life's walk!
www.regentstudies.com

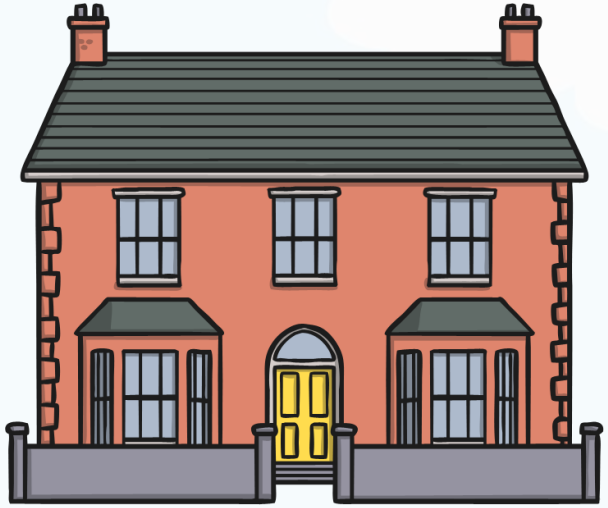

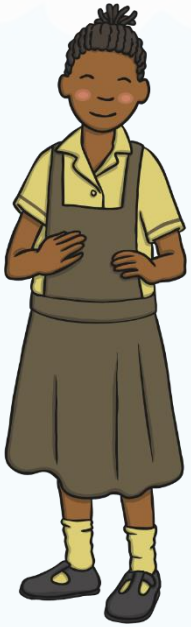

Evie left school at 3 o'clock.
It took her half an hour to walk home.
What time did she get home?

Show answer

half past 3

REGENT STUDIES
Focused education on life's walk!
www.regentstudies.com

# Which times are longer than one day?

| | | |
|---|---|---|
| 1 second | 1 year | 1 minute |
| 1 hour | 1 month | 1 week |

Show answers

REGENT STUDIES
Focused education on life's walk!
www.regentstudies.com

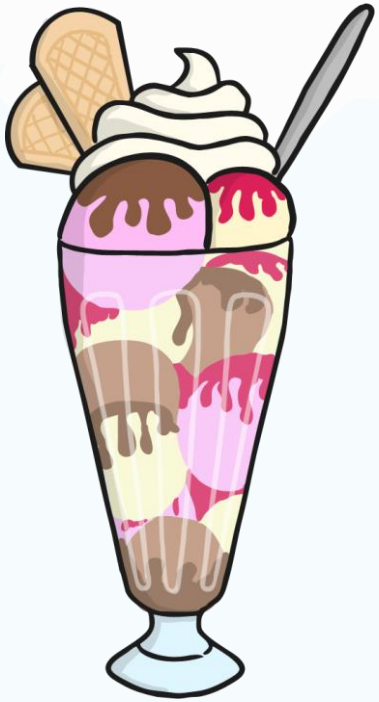

Tomek buys an ice cream sundae for 10p.
He pays for it with a 20p coin.
How much change does he get?

10p

Show answer

REGENT STUDIES
Focused education on life's walk!
www.regentstudies.com

# Mali has 10p in her purse.

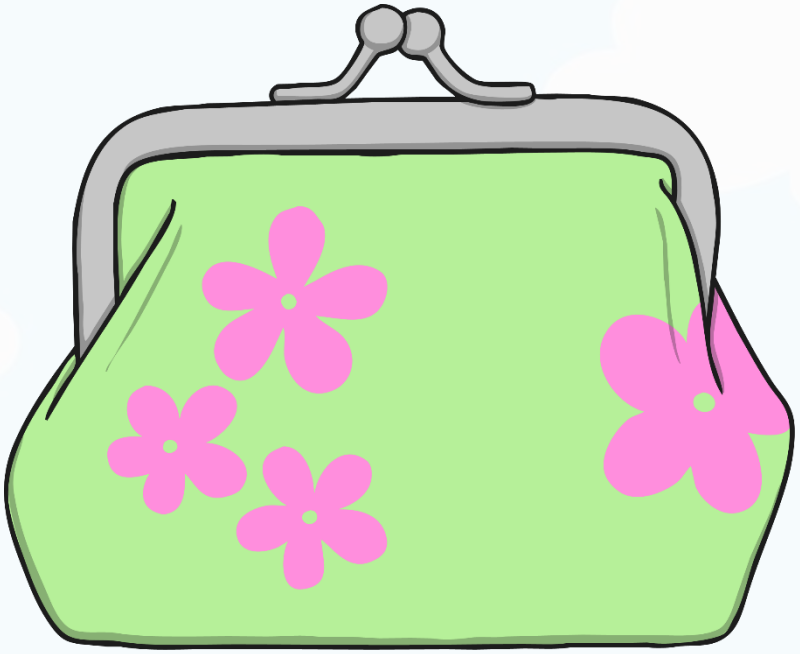

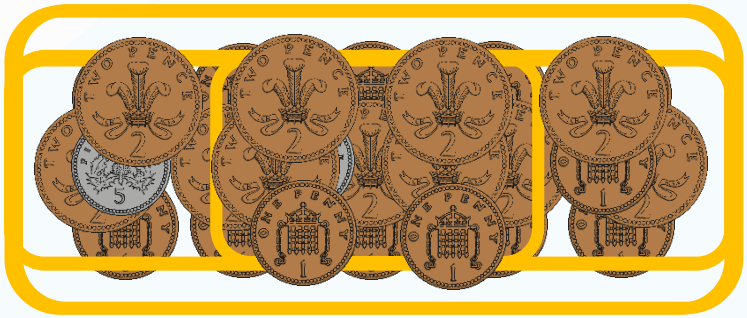

# Which coins might she have?

Show answers

REGENT STUDIES
Focused education on life's walk!
www.regentstudies.com

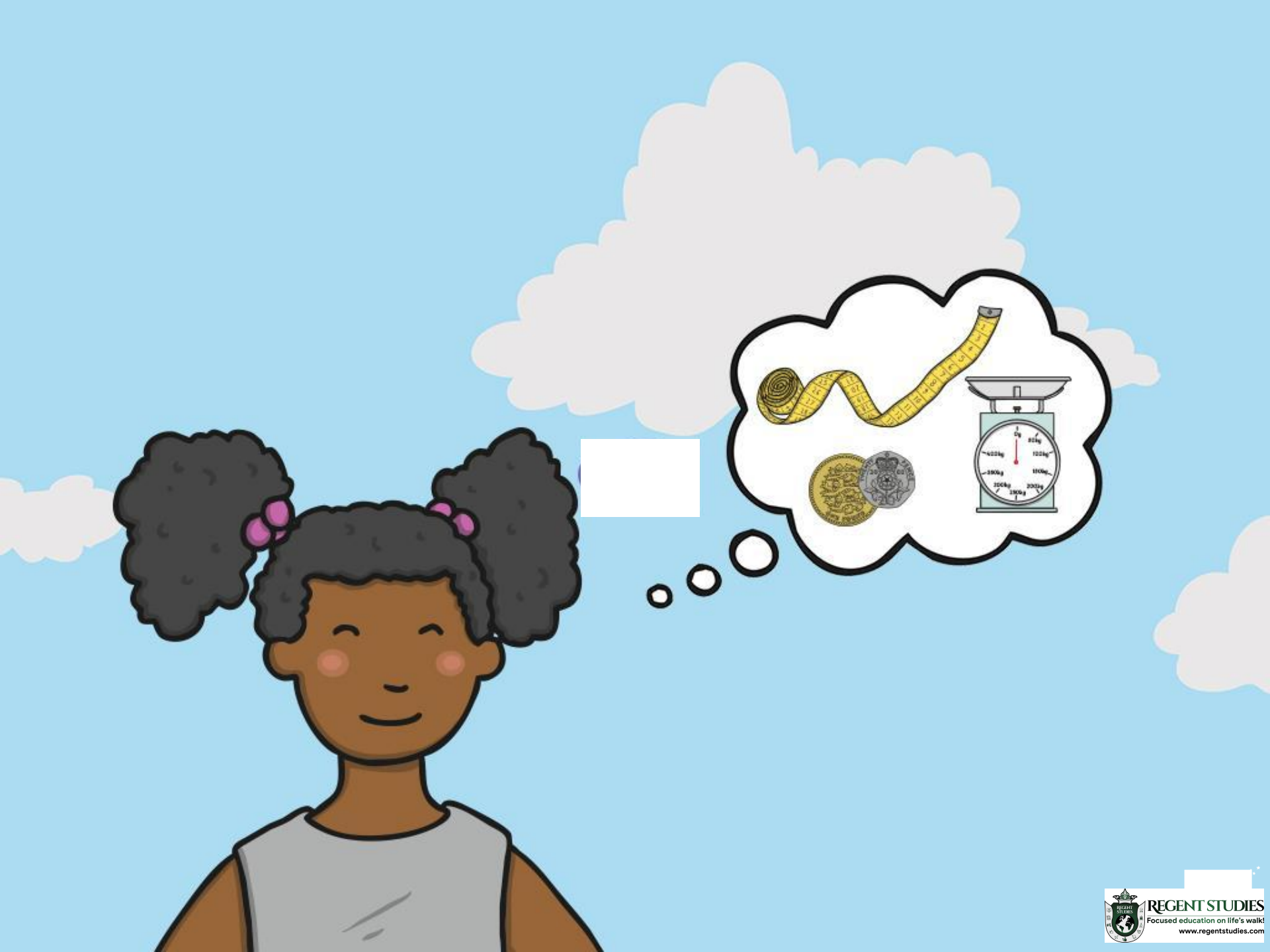

REGENT STUDIES
Focused education on life's walk!
www.regentstudies.com